Geometrie

1 a)

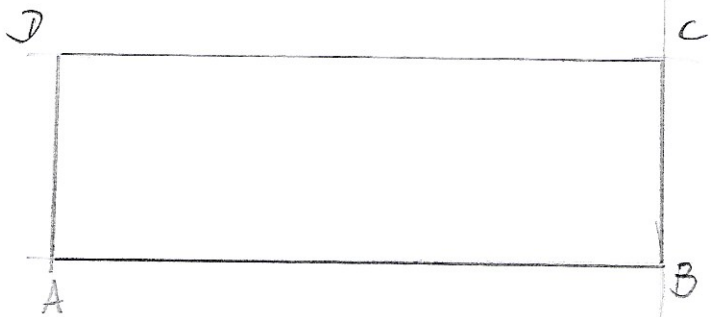

b)

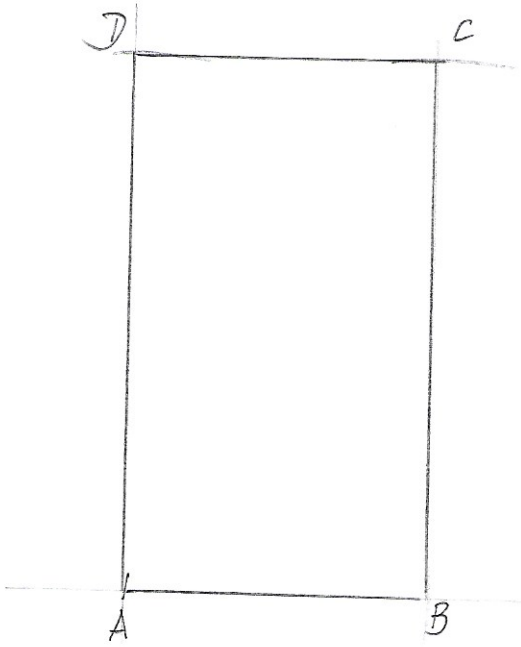

c)

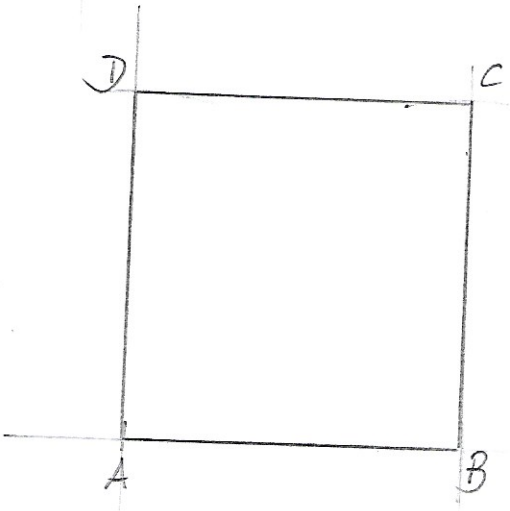

d)

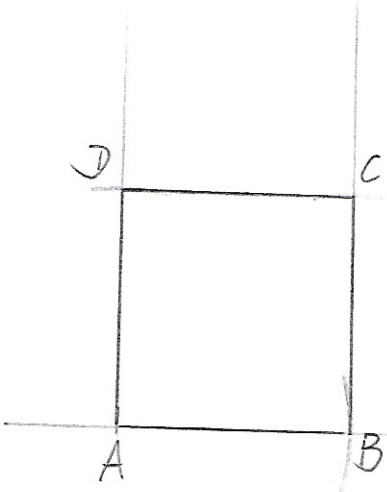

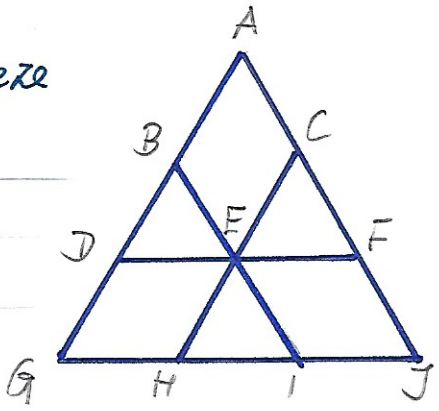

2

Dreiecke	Parallelogramme	Trapeze
DEB	GHED	ABEF
EFC	IJFE	GIED
HIE	ECAB	HIFE
GIB		GJFD
HJC		JABI
DFA		AGHC
GJA		ADEC
		FABE

3 a) Figur = Quadrat
prüfen: Seitenlängen, parallele Seiten, rechte Winkel

d)

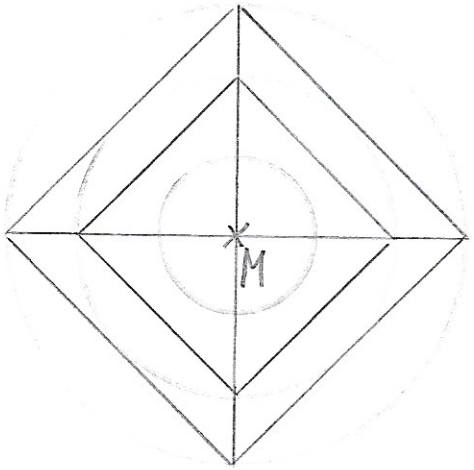

$r_1 = 3cm$; $r_2 = 1cm$

e) prüfen wie in c)

f) individuelle Lösungen